EM CASA

DATA: ____/____/2020

ALUNO(A): _____ EDUCAÇÃO INFANTIL

PROFESSOR(A): _____ **INFANTIL 3** TURMA: _____ TURNO: _____

01.EM CADA ÁRVORE, DESENHE A QUANTIDADE DE FRUTO QUE SE PEDE.

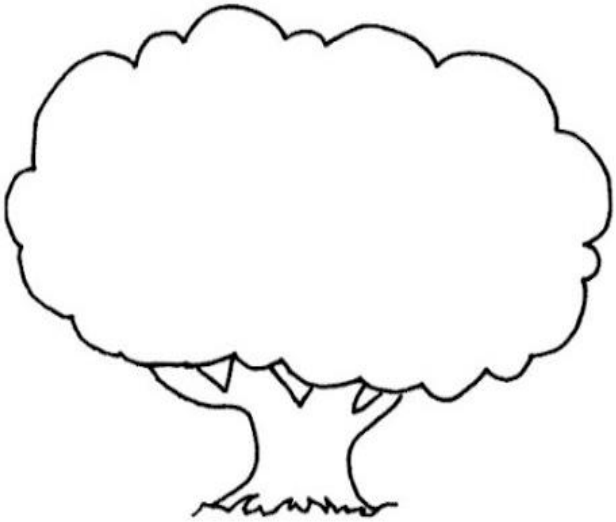

5

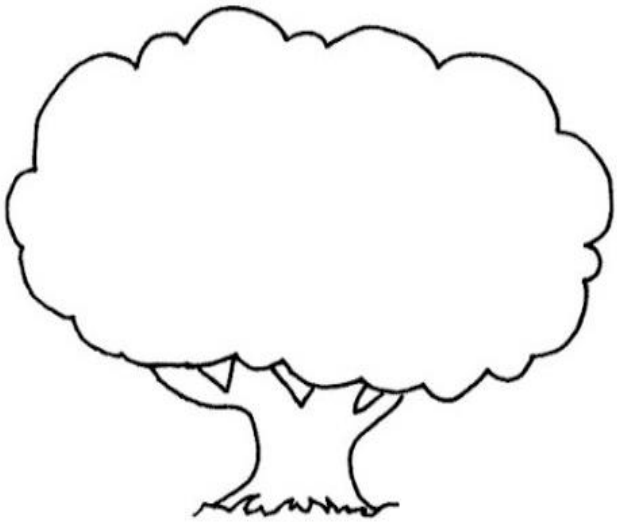

7

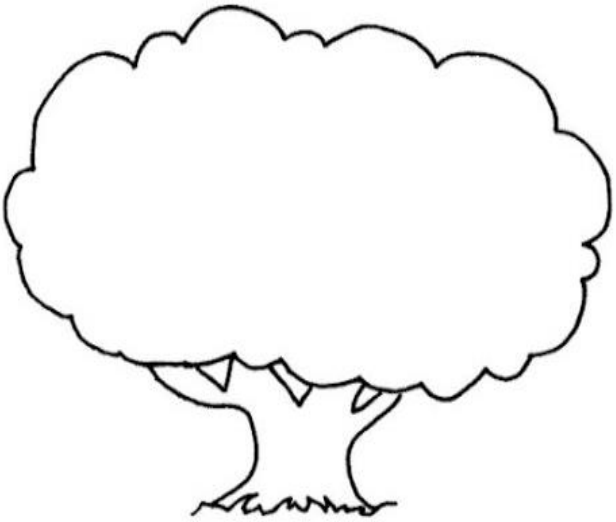

4

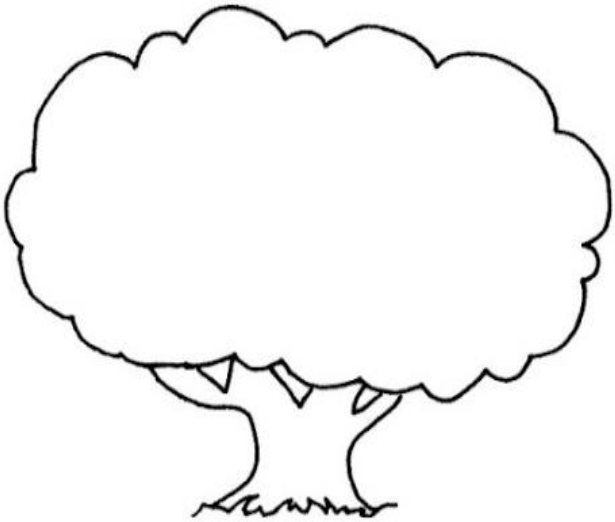

9